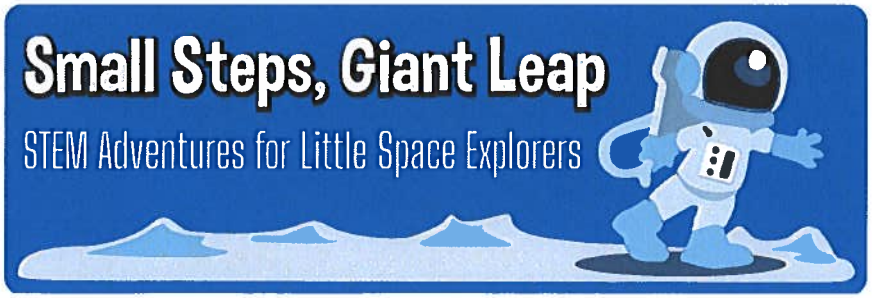

Rocket Countdown

Can you count to 10? How about counting backwards from 10 to 1?
When rockets are launched into space, there is always a countdown right before launch.
Let's practice counting and writing our numbers.

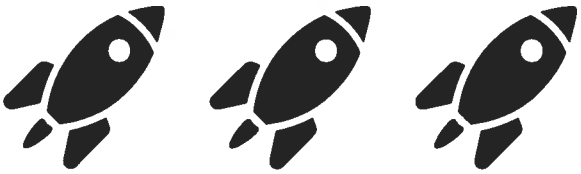

On the provided worksheet, count how many rockets there are for each number and then write that number.

3

three

4425 Arrowswest Drive, Colorado Springs, CO, 80907 – 719-337-5688 – www.DiscoverSpace.com

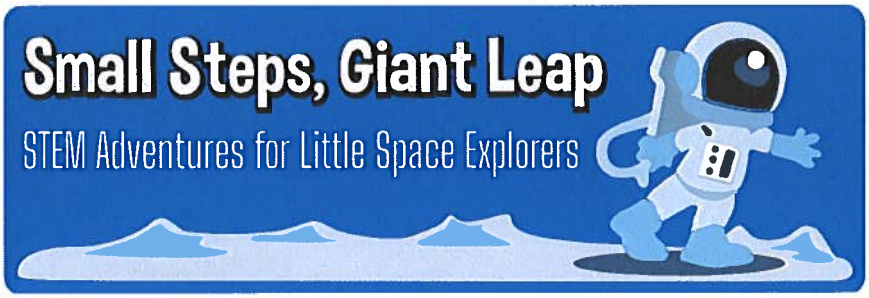

Name: _____

Rocket Countdown

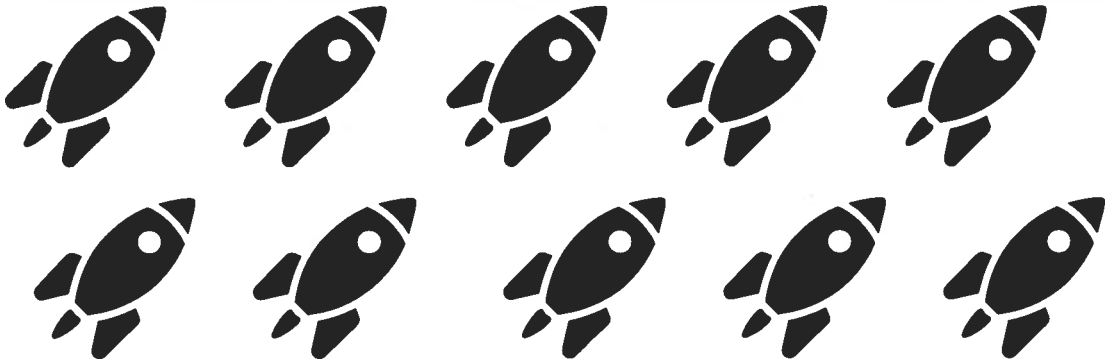

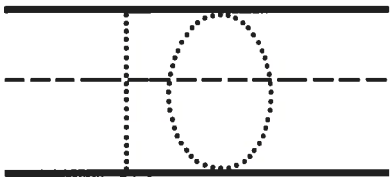

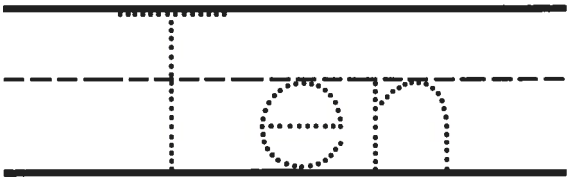

Small Steps, Giant Leap

STEM Adventures for Little Space Explorers

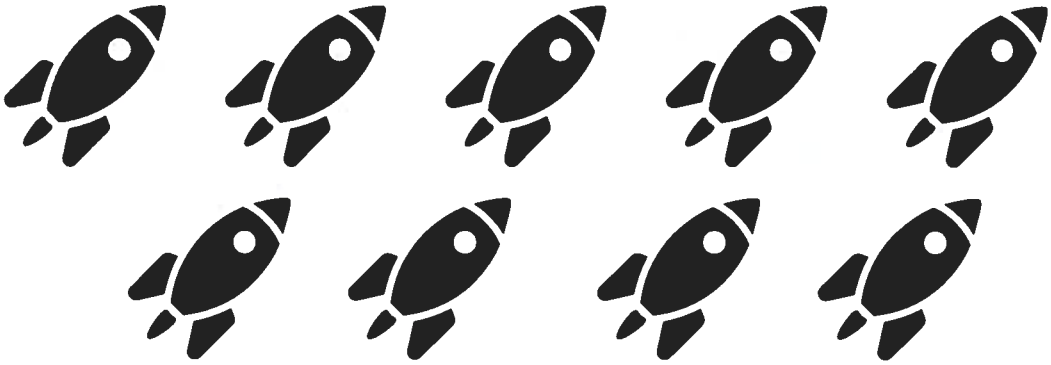

9 Nine

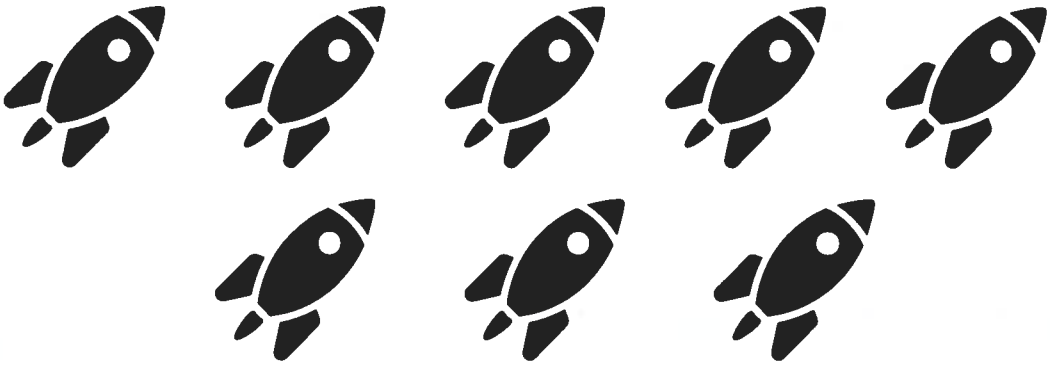

8 Eight

Small Steps, Giant Leap

STEM Adventures for Little Space Explorers

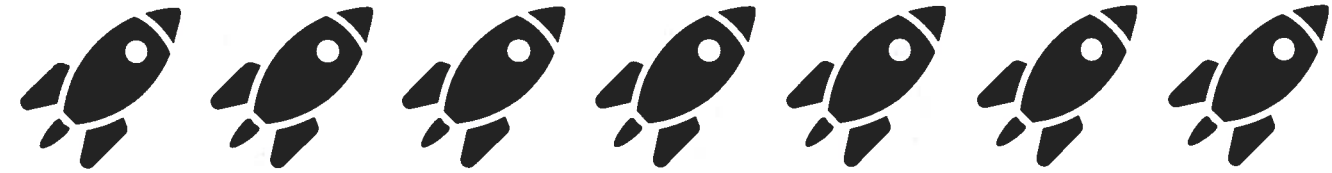

7 Seven

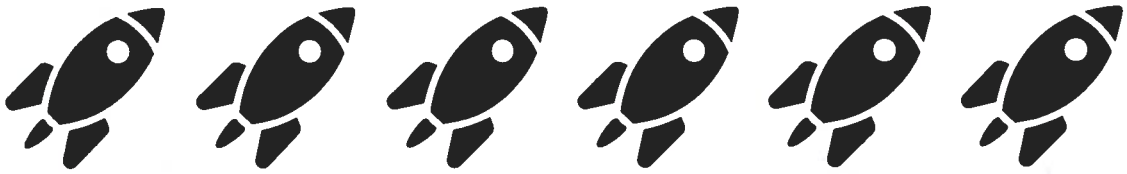

6 Six

Small Steps, Giant Leap

STEM Adventures for Little Space Explorers

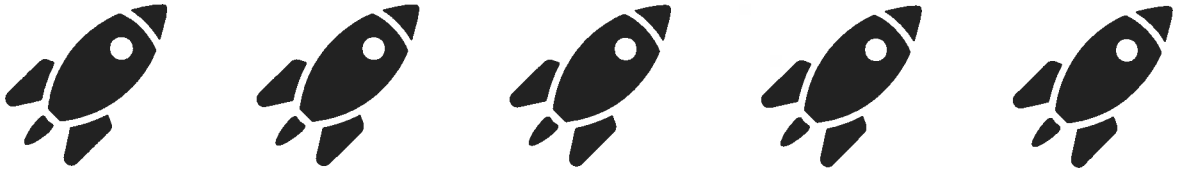

5 Five

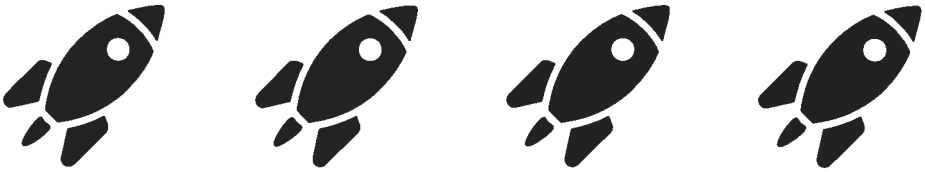

4 Four

Small Steps, Giant Leap

STEM Adventures for Little Space Explorers

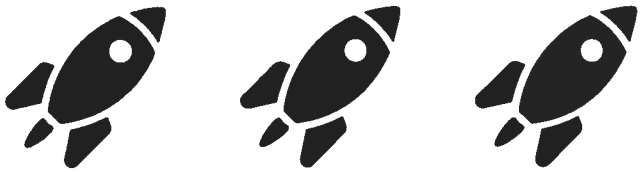

3 Three

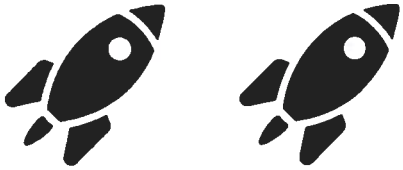

2 Two

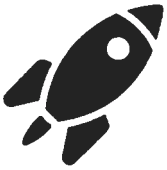

1 One